Numbers to 10, counting & adding

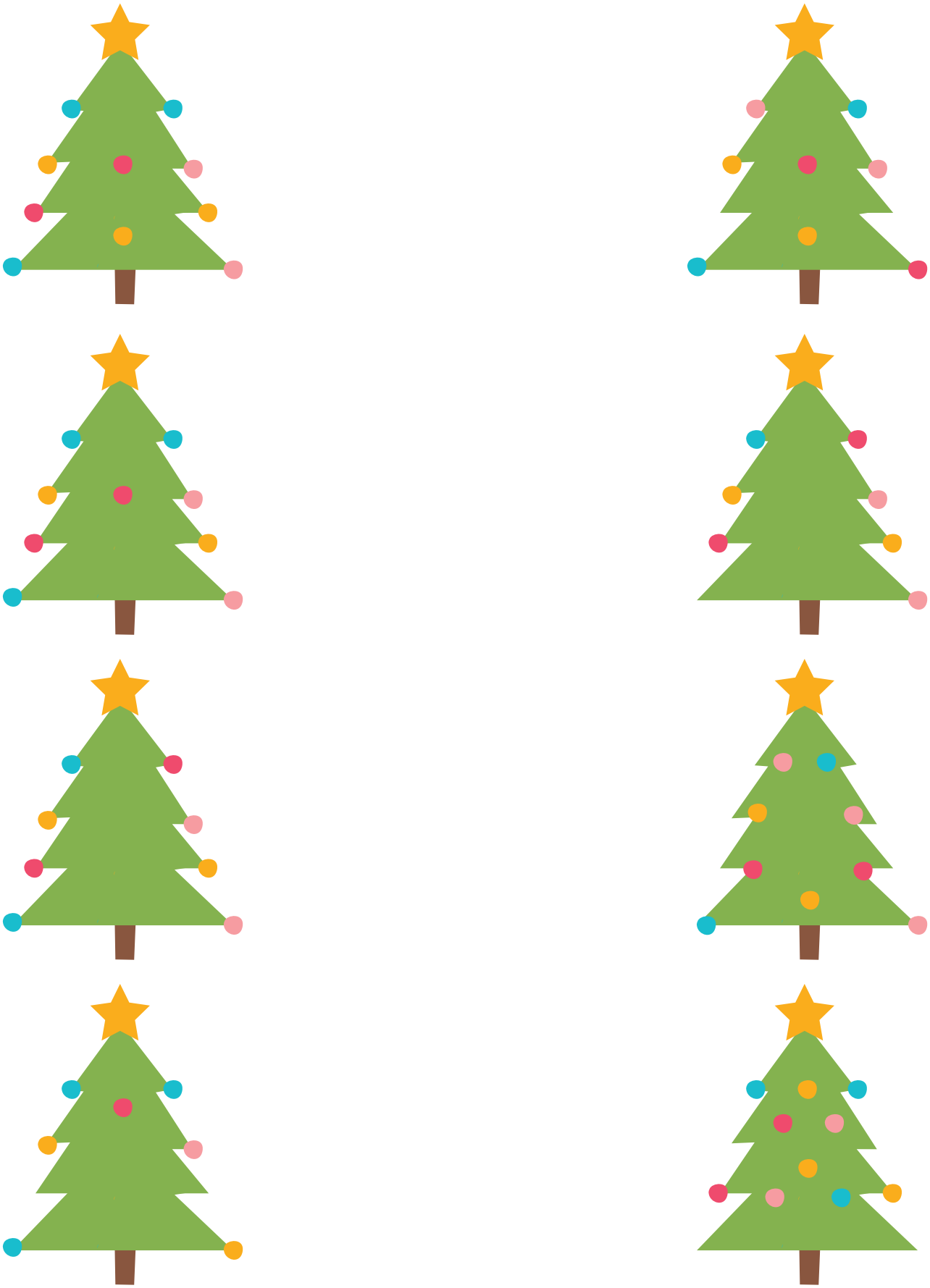

▶ Draw a line to join the Christmas trees that have the same number of baubles.

Numbers to 10, counting & adding

▶ How many lightbulbs are lit on the Christmas string lights?

a

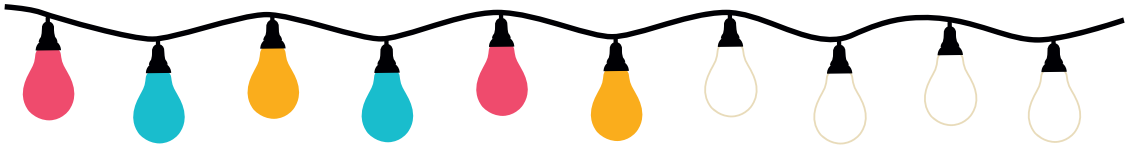

b

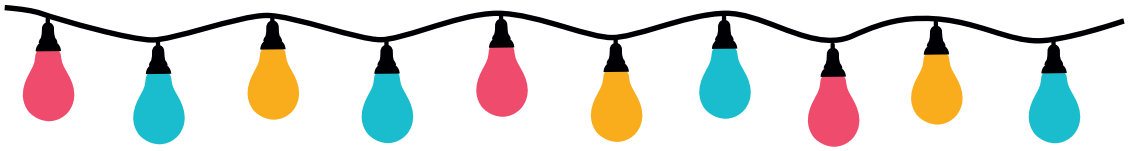

c

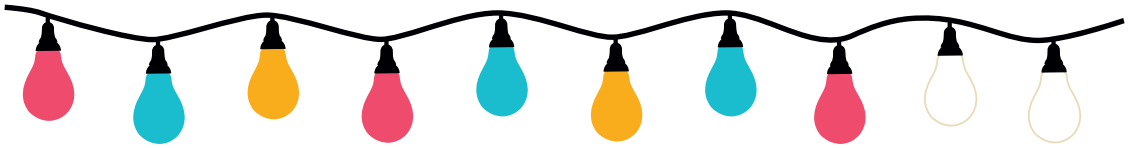

d

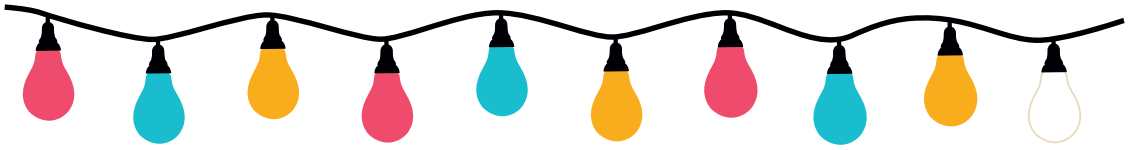

e

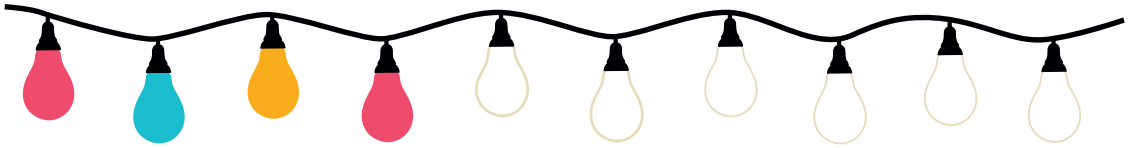

f

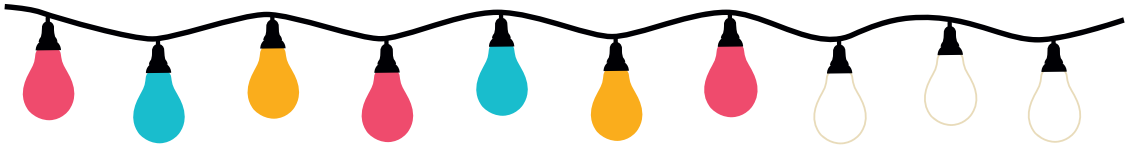

g

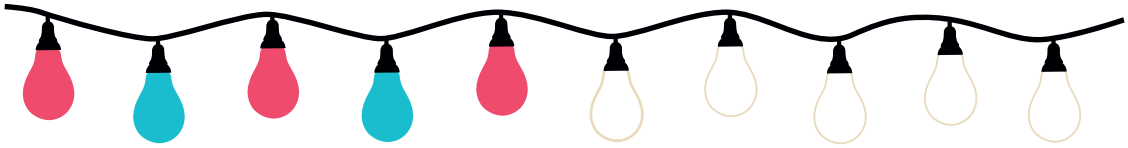

h

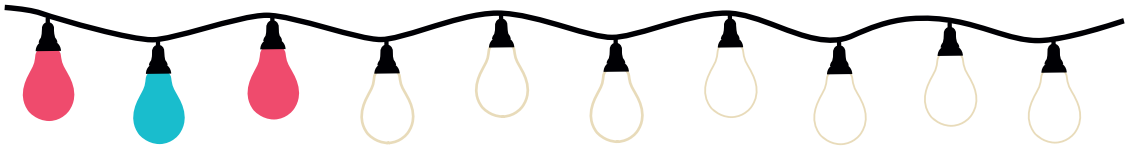

Numbers to 10, counting & adding

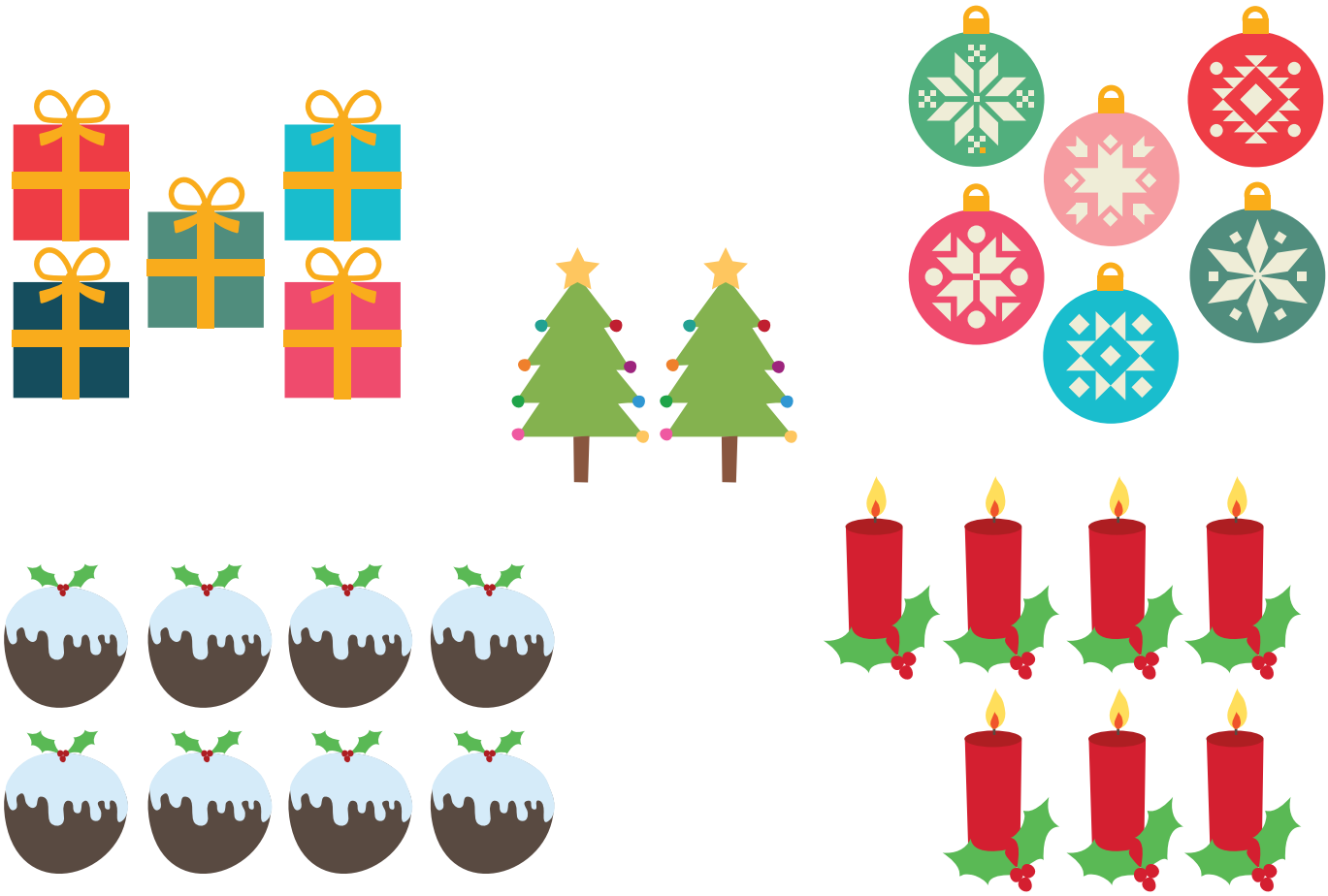

▶ Trace the numbers in the circles and then draw a line from each circle to the correct picture. Then draw a line from the picture to the correct word.

2 5 6 7 8

two eight seven

six five

Numbers to 10, counting & adding

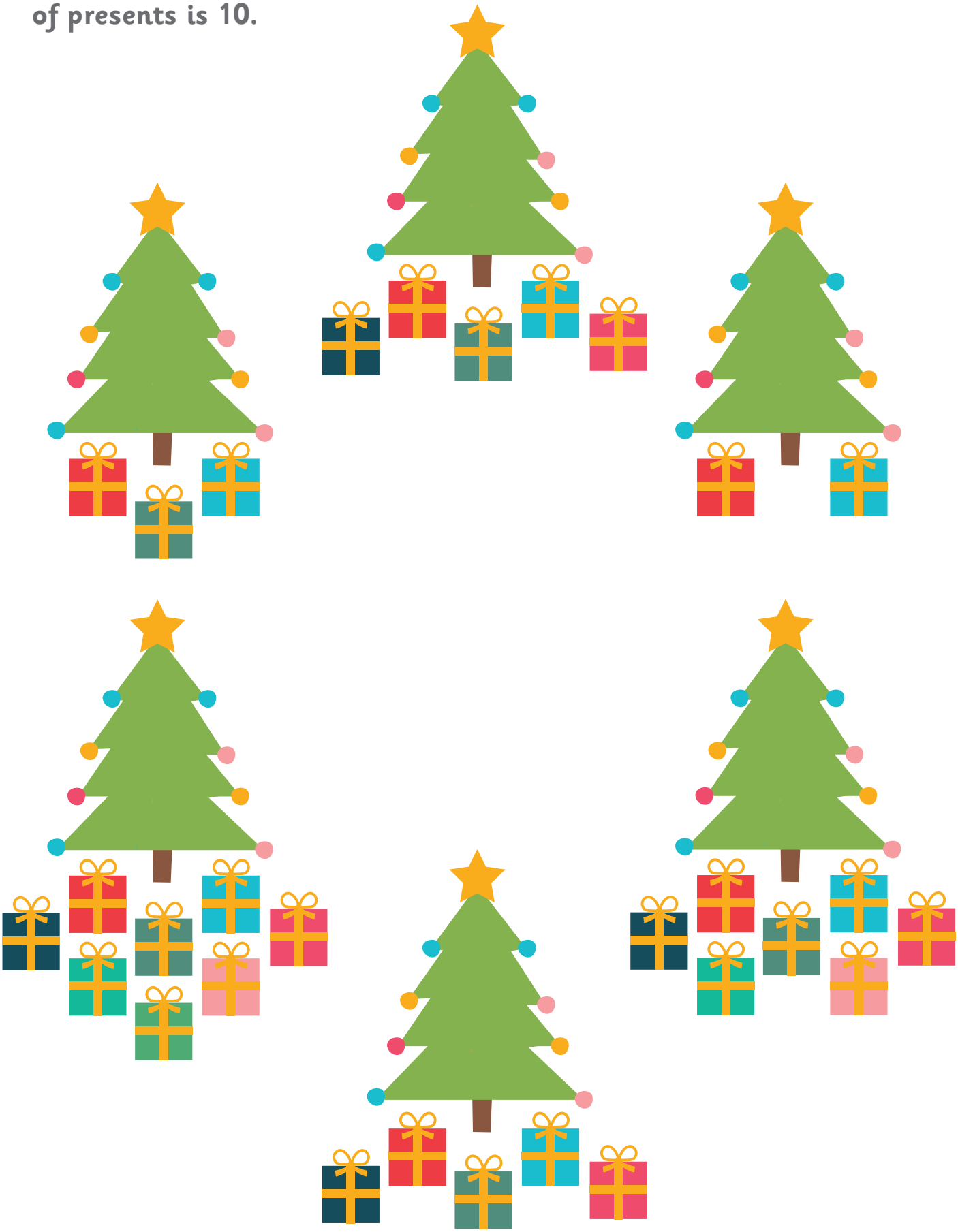

▶ Each Christmas tree has a different number of presents underneath it. Draw a line to join the pairs of Christmas trees where the total number of presents is 10.

Numbers to 10, counting & adding

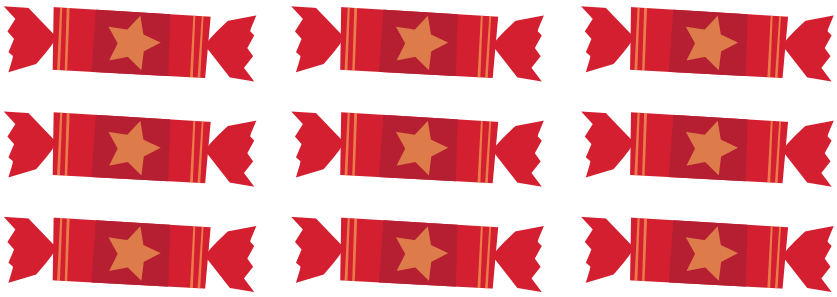

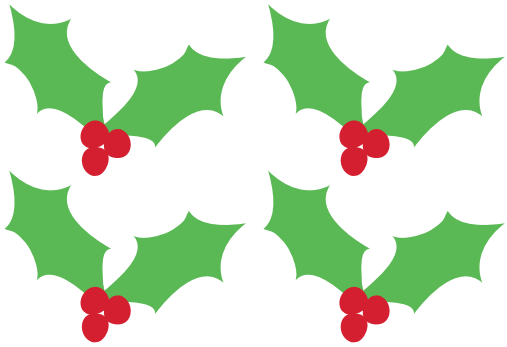

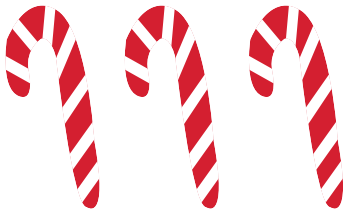

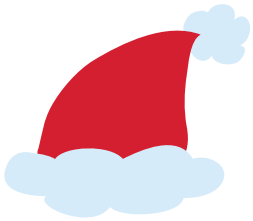

▶ Trace the numbers in the circles and then draw a line from each circle to the correct picture. Then draw a line from the picture to the correct word.

1 3 4 9 10

nine one four

ten three

Numbers to 10, counting & adding

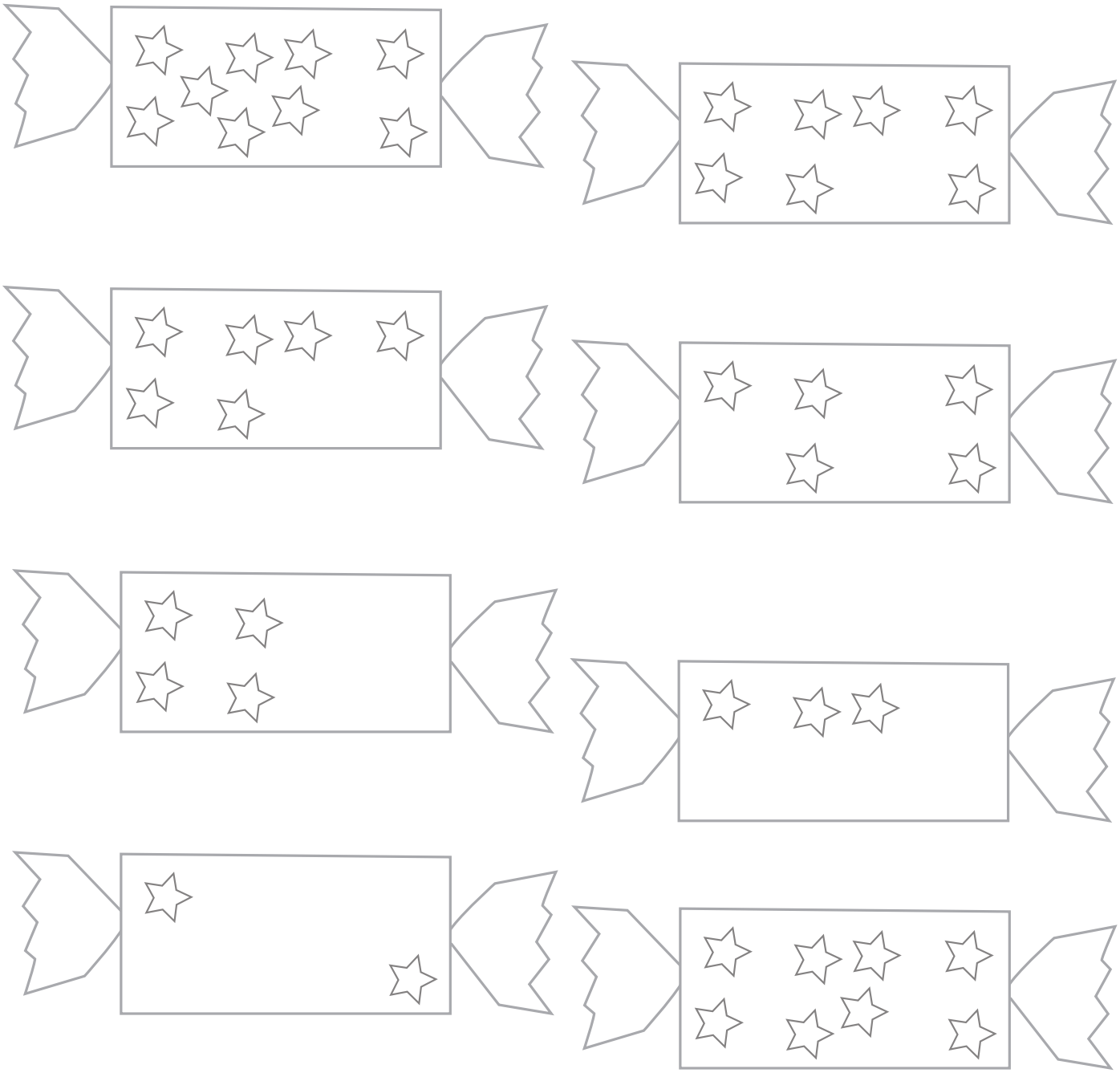

▶ **Draw the missing stars on the Christmas crackers so that each one has a total of 10 stars.**

Numbers to 10, counting & adding

▶ Add both sets of items together to find the total.

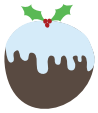
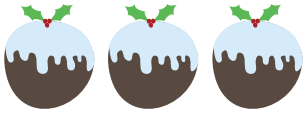

☐ + plus ☐ = a total of ☐

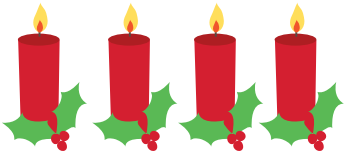
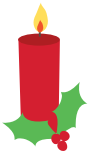

☐ + plus ☐ = a total of ☐

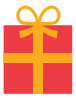
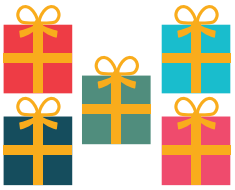

☐ + plus ☐ = a total of ☐

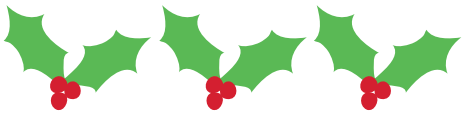
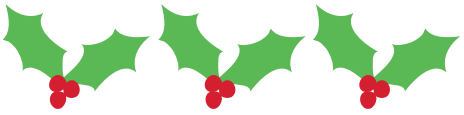

☐ + plus ☐ = a total of ☐

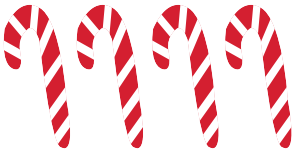
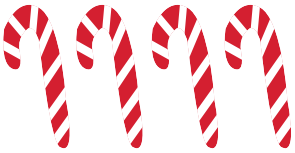

☐ + plus ☐ = a total of ☐

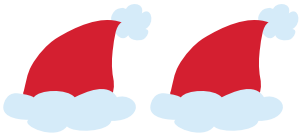
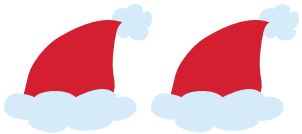

☐ + plus ☐ = a total of ☐

Numbers to 10, counting & adding

▶ Add both sets of items together to find the total.

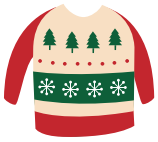

+ plus

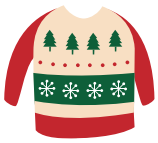

= a total of

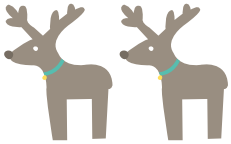

+ plus

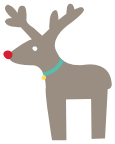

= a total of

+ plus

= a total of

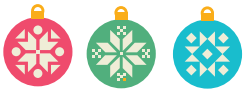

+ plus

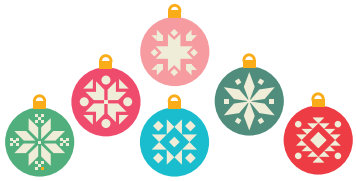

= a total of

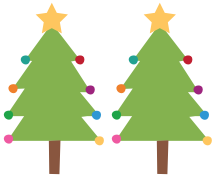

+ plus

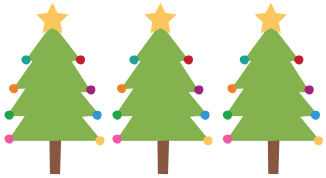

= a total of

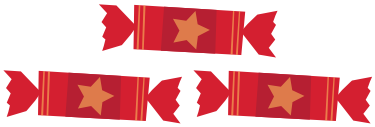

+ plus

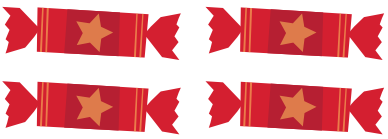

= a total of